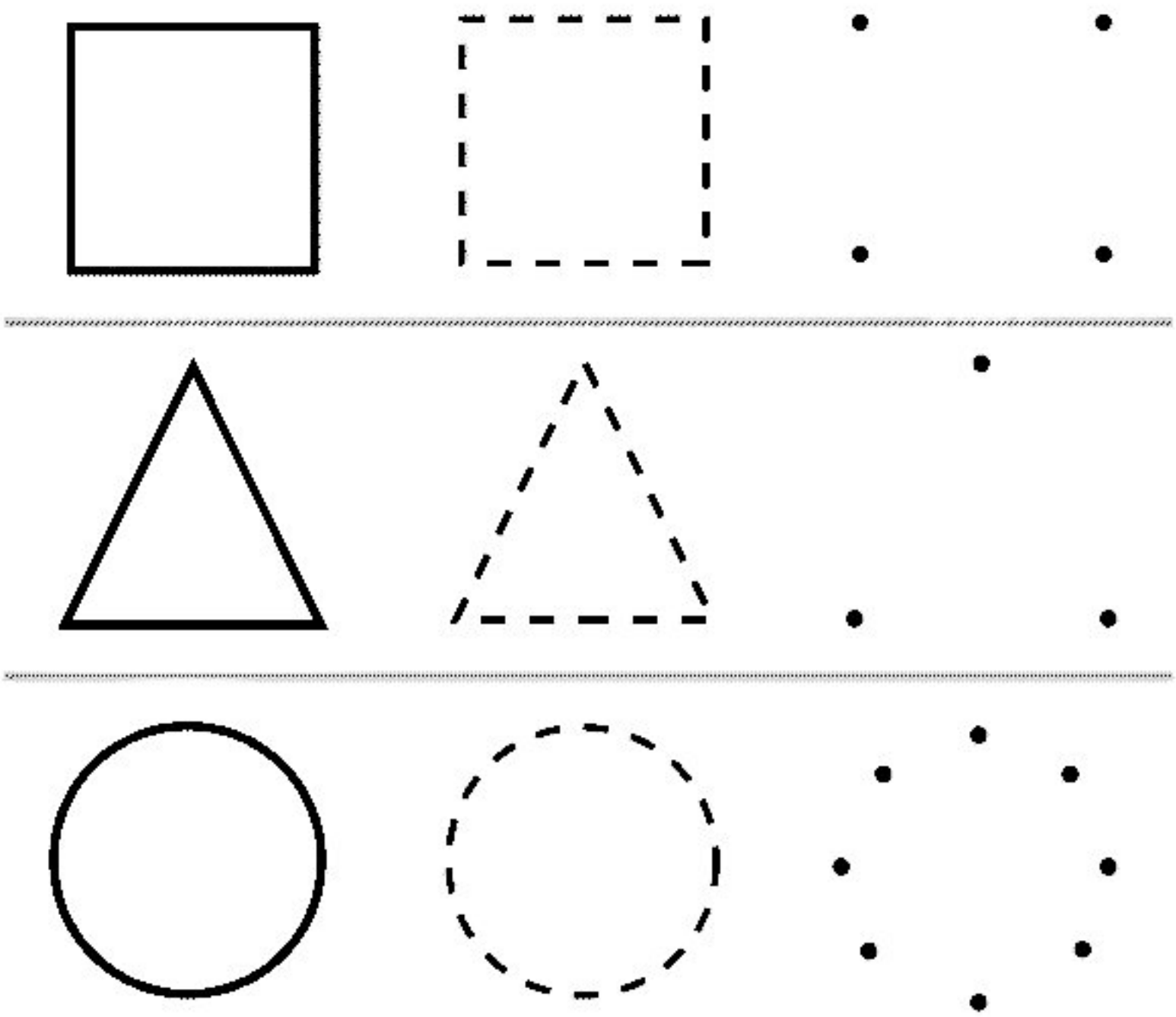

1 + ☐ = 5

☐ + 4 = 10

3 + ☐ = 8

☐ + 3 = 6

2 + ☐ = 3

☐ + 6 = 7

3 + ☐ = 4

☐ + 1 = 2

לַעֲבוֹר עַל הצורות בְּעִפָּרוֹן וְלִכְתוֹב
אֶת הַמִּסְפָּר בְּצוּרָה המתאימה.

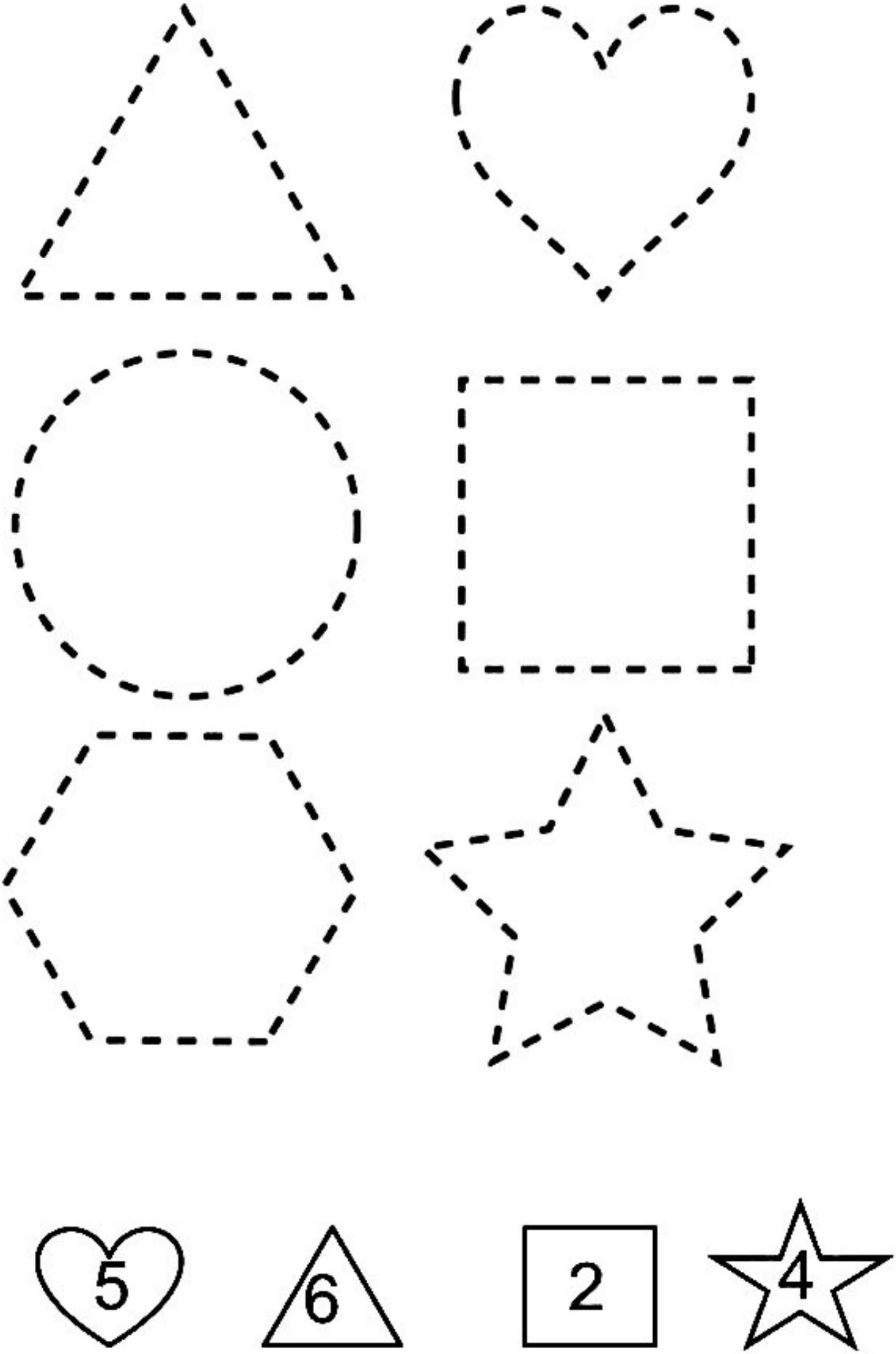

לִצְבוֹעַ אֶת הַנְּקוּדוֹת עִם הַמִּסְפָּר **הַמַּתְאִים**.

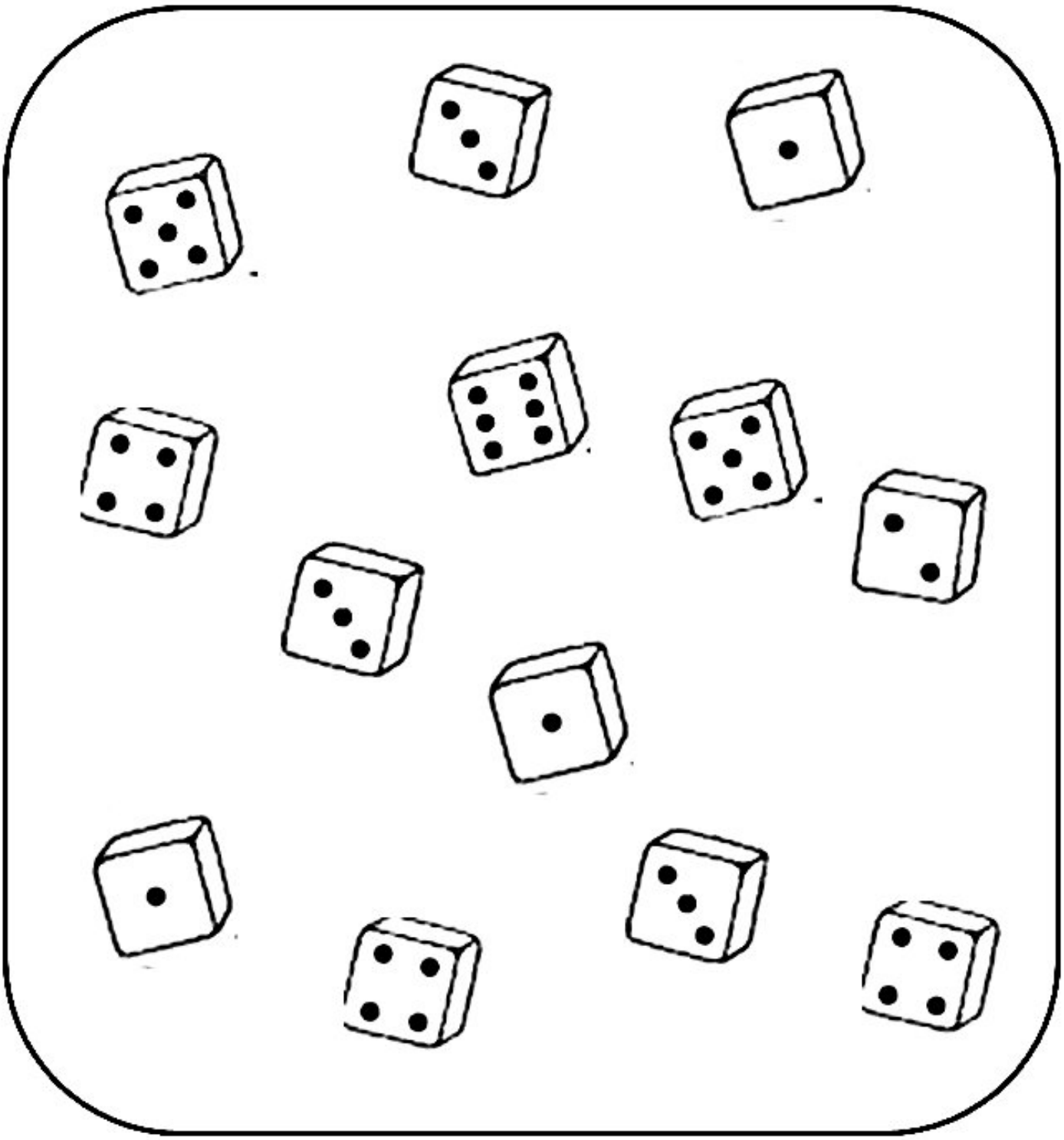

4

1

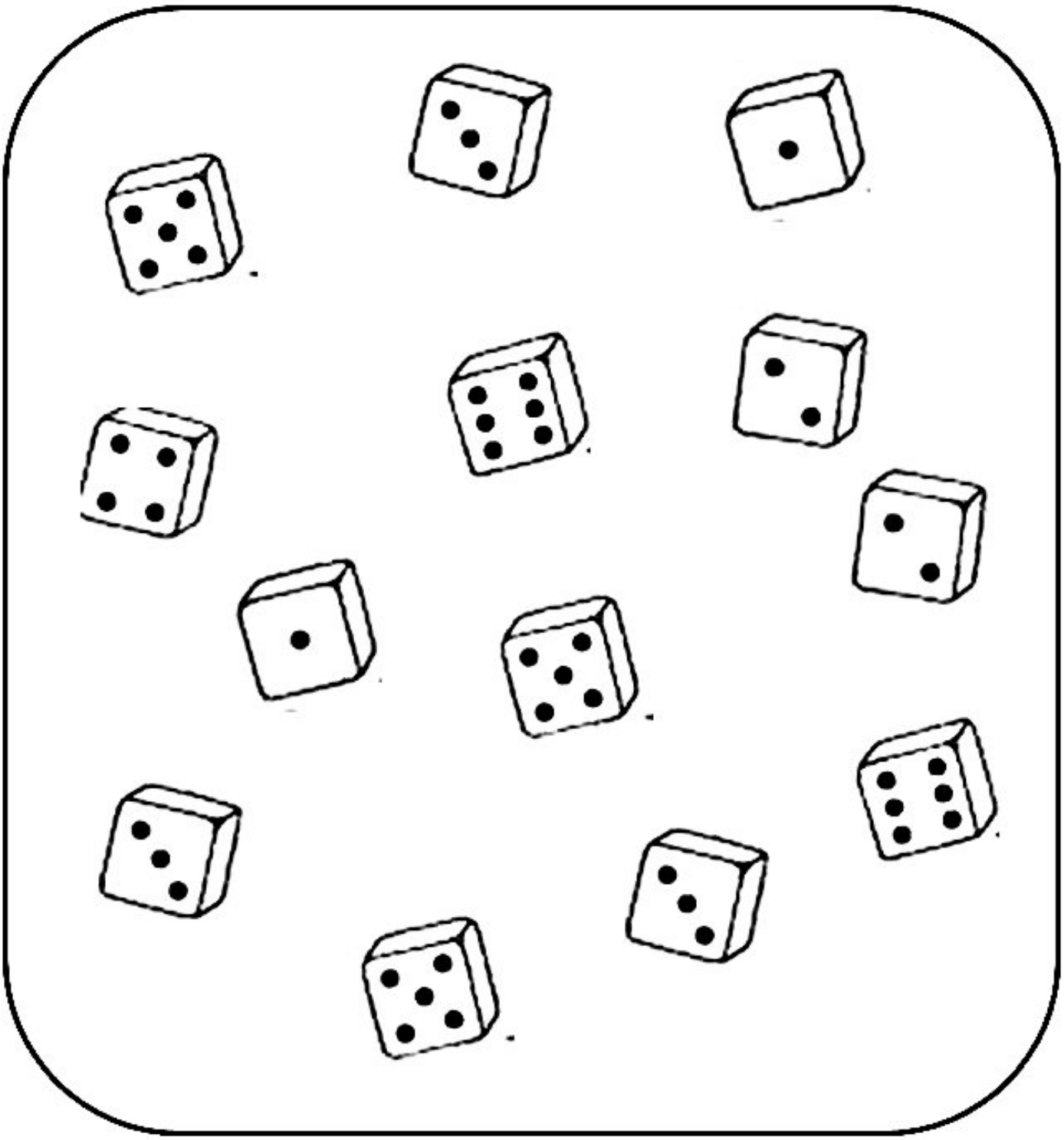

לִצְבוֹעַ אֶת הַנְּקוּדוֹת עִם הַמִּסְפָּר **הַמַּתְאִים**.

3

5

לַעֲבוֹר עַל הצורות בְּעִפָּרוֹן וְלִכְתוֹב אֶת הַמִּסְפָּר בְּצוּרָה המתאימה.

לְצַיֵּר אֶת הצורות השְׁחוֹרוֹת בְּתוֹך הצורות המַתְאִימוֹת.

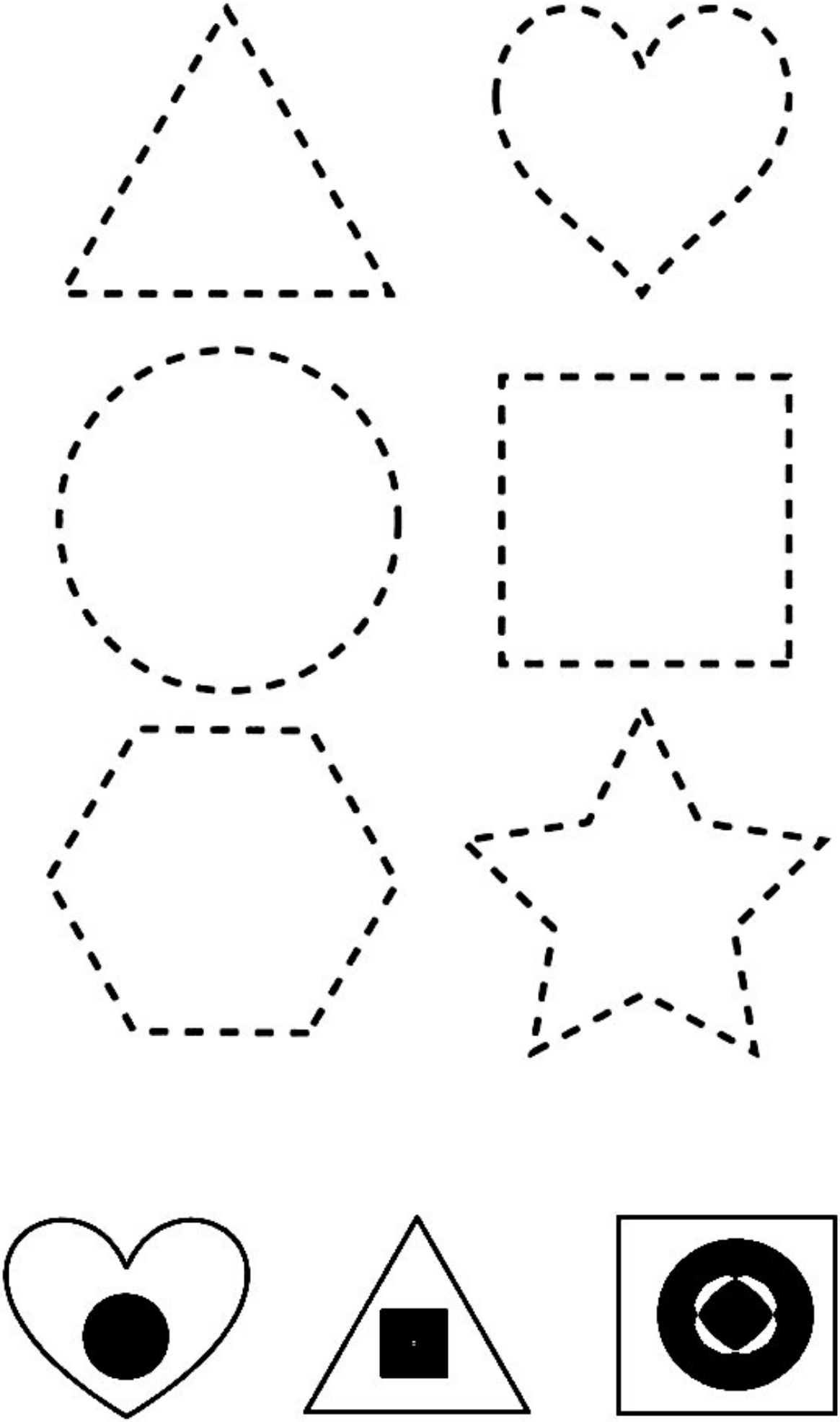

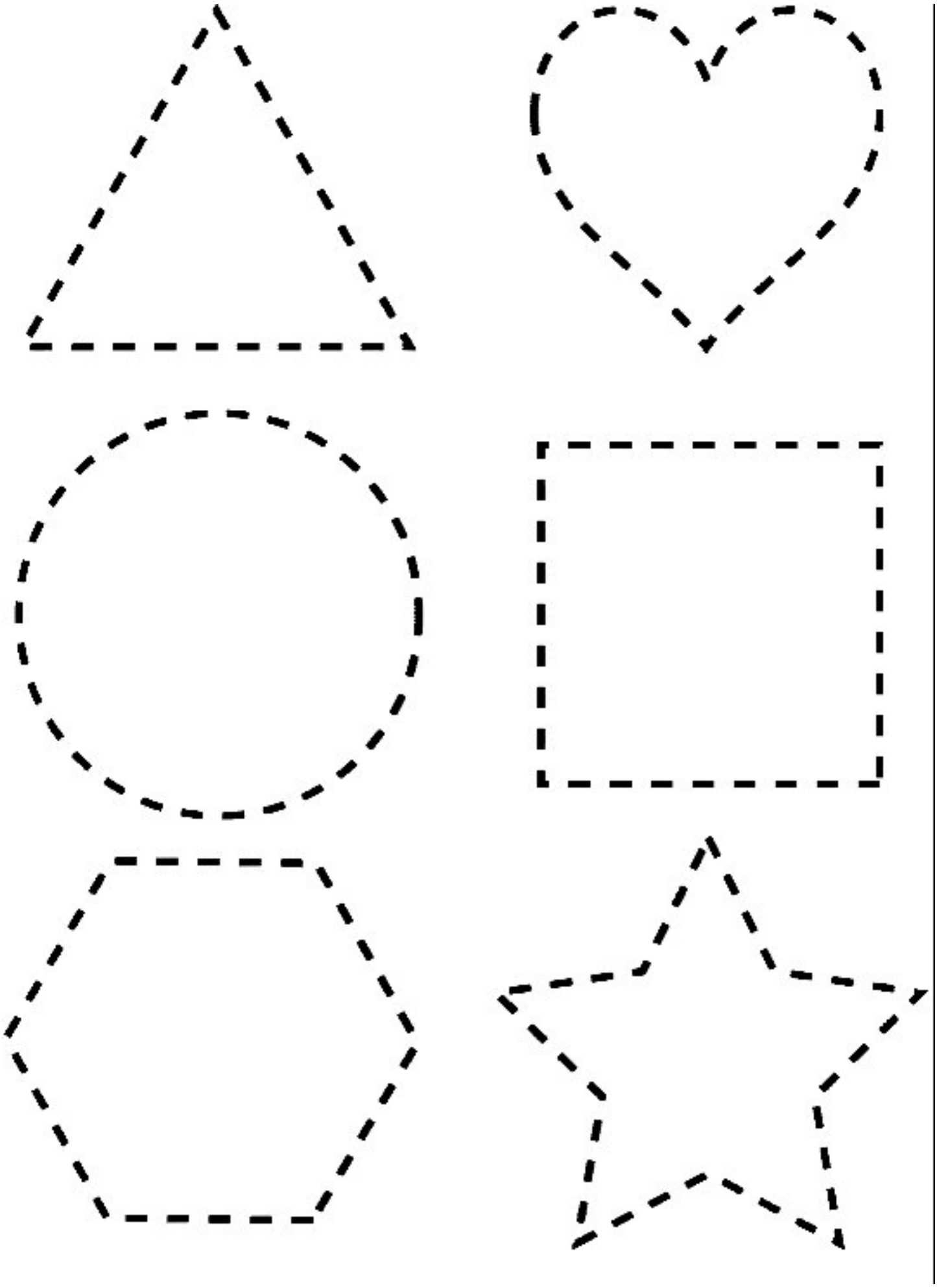

Vamos juntar os elementos? Observe e complete.

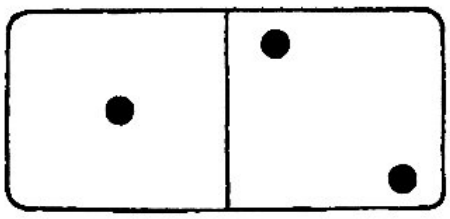

1 + 2 = 3

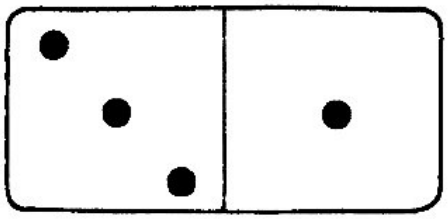

___ + ___ = ___

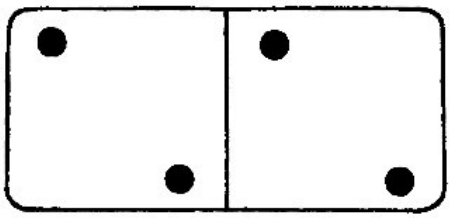

___ + ___ = ___

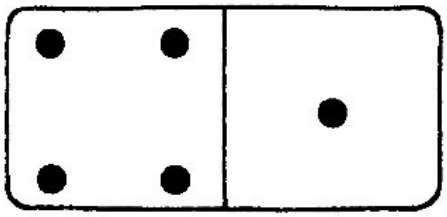

___ + ___ = ___

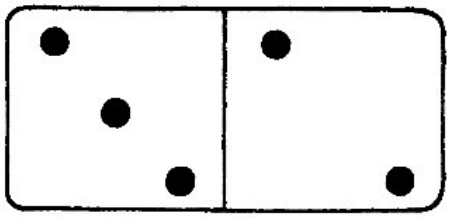

___ + ___ = ___

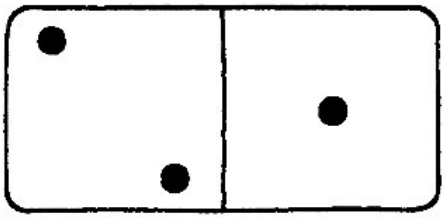

___ + ___ = ___

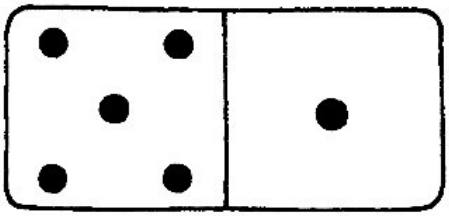

___ + ___ = ___

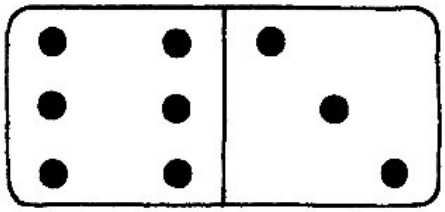

___ + ___ = ___

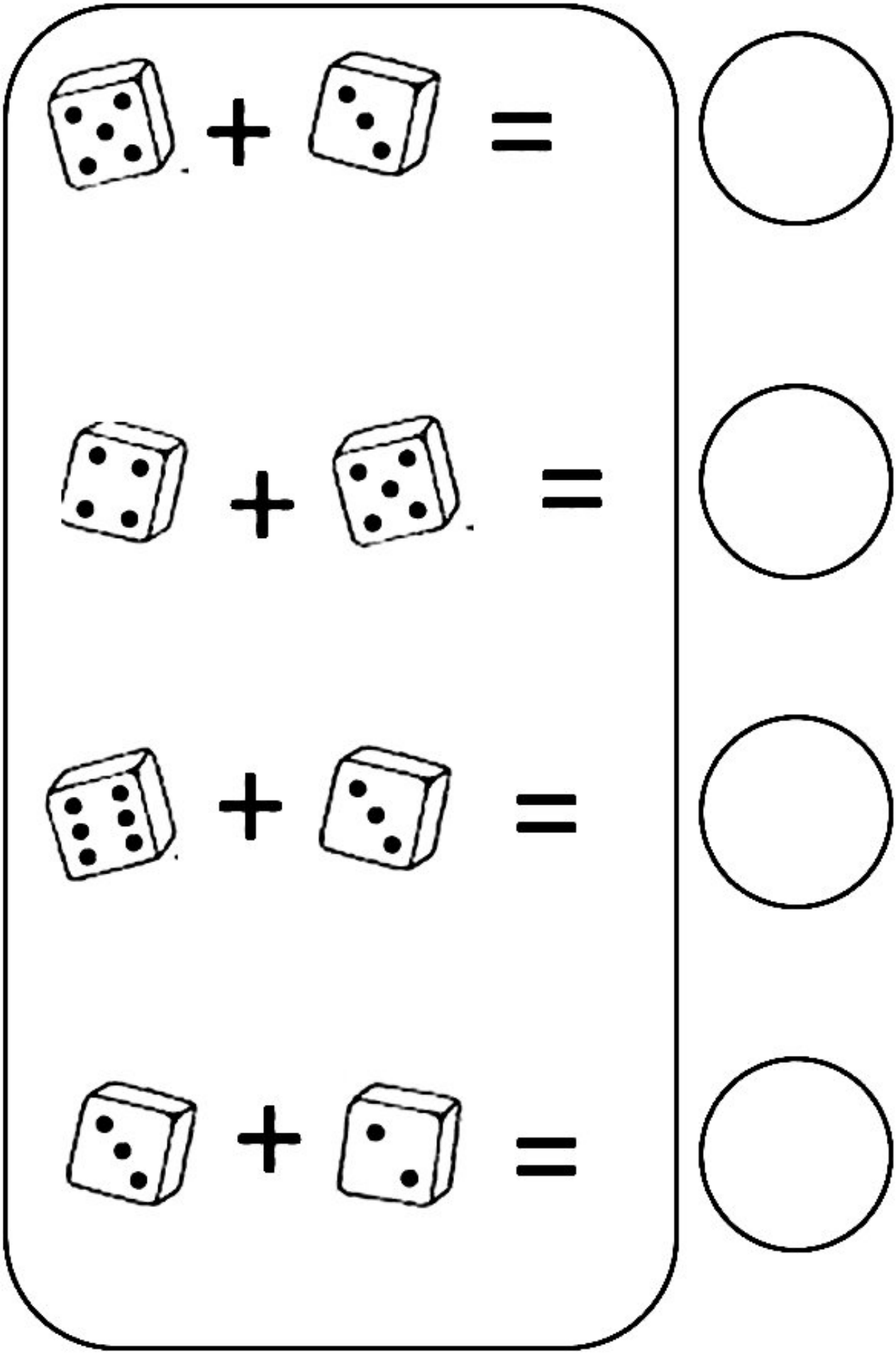

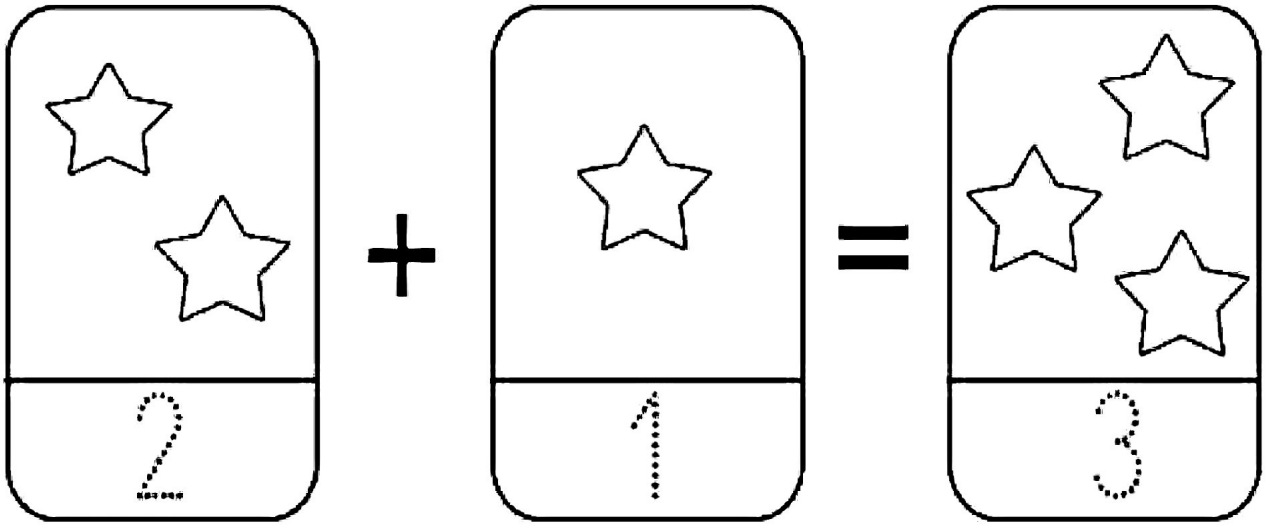

לְחַבֵּר אֶת הקוּבִּיּוֹת וּלְכְתוֹב
אֶת הַתּוֹצָאָה בְּתוֹך הַעִגּוּל.

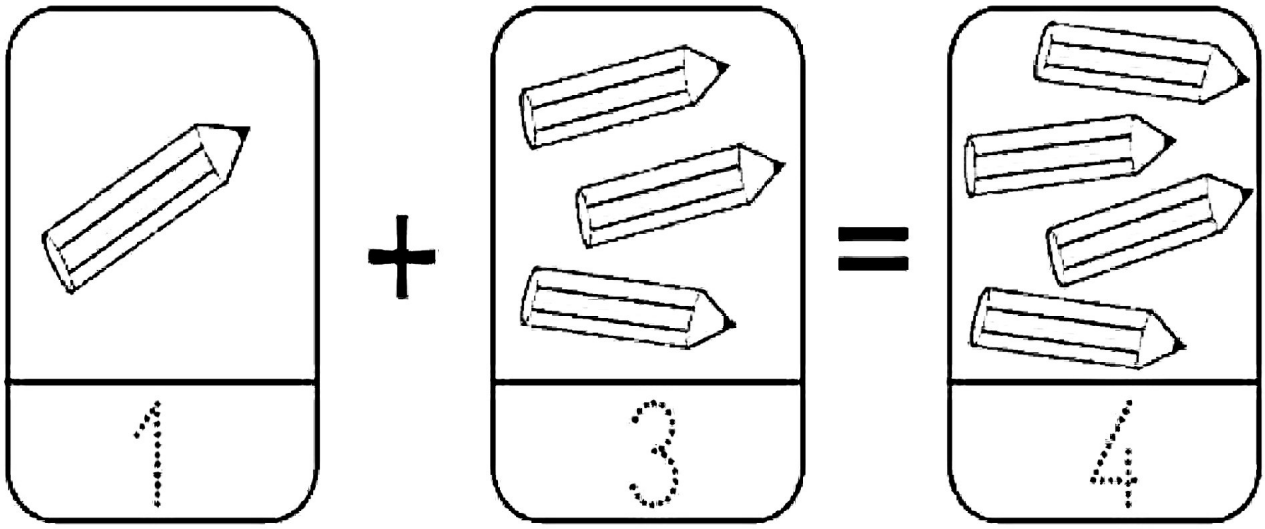

2
+
1
=
3

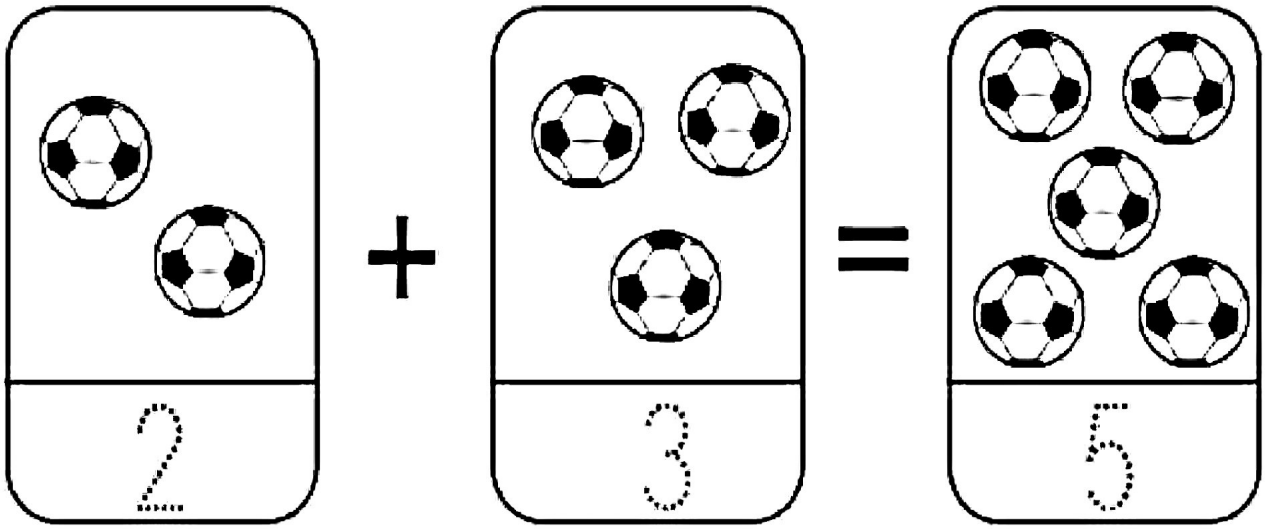

1
+
3
=
4

2
+
3
=
5

5 + 3 = ☐

1 + 4 = ☐

2 + 4 = ☐

7 + 1 = ☐

6 + 2 = ☐

3 + 3 = ☐

Tienes más materiales educativos en http://www.vedoque.com y http://vedoque.blogspot.com

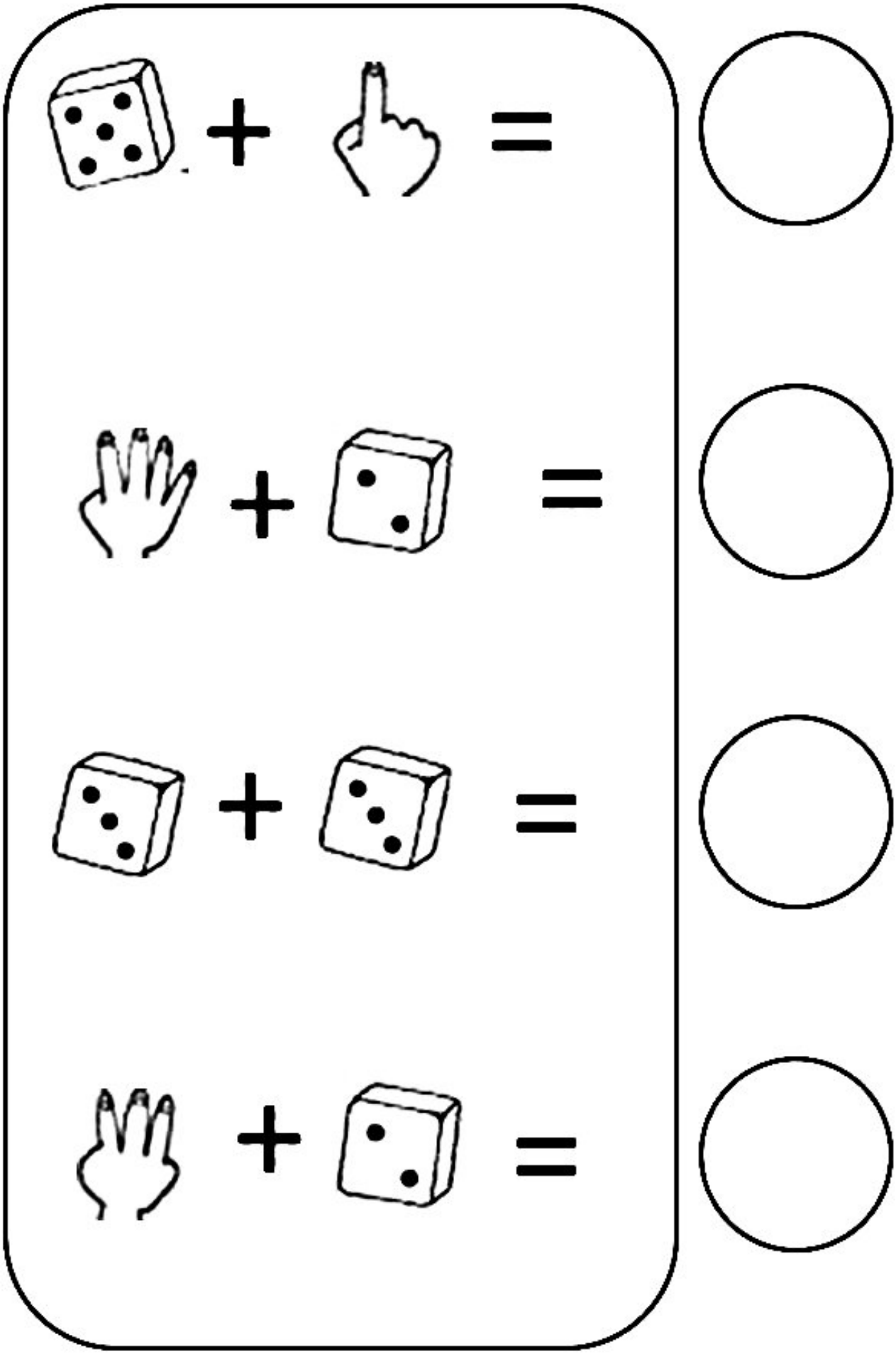

לְחַבֵּר אֶת הקוּבִּיוֹת והאֶצְבָּעוֹת
וכְתוֹב אֶת התּוֹצָאָה בְּתוֹך העִגוּל.